שְׁבָרִים בְּסִיסִיִּים - חֵלֶק 1:

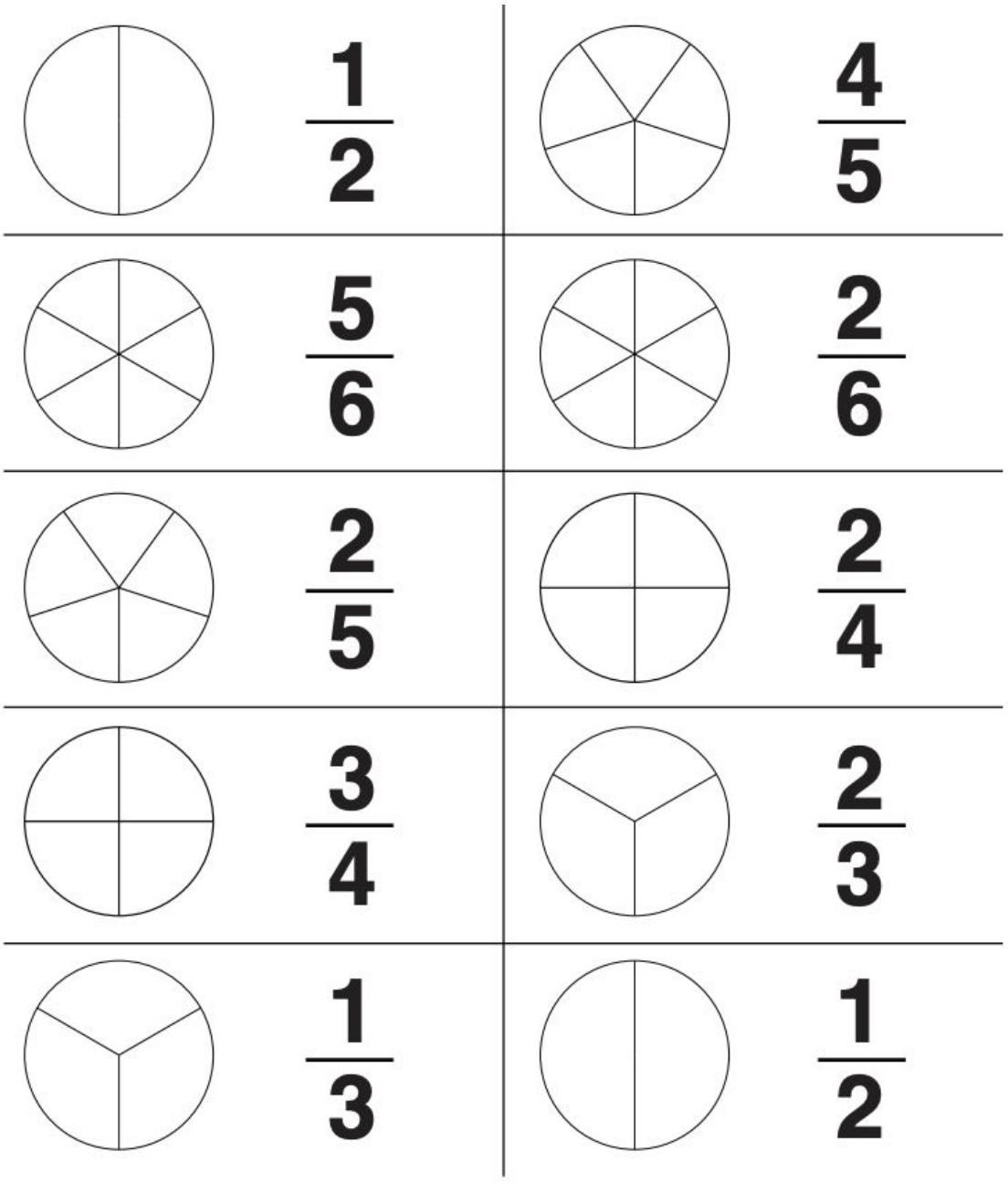

צִבְעוּ בָּעִגּוּל אֶת הַחֵלֶק הַמְּיַצֵּג אֶת הַשֶּׁבֶר הַמַּתְאִים:

© כל הזכויות שמורות לאתר גולות karnafim.co.il | אין להפיץ, להעתיק, למכור או לעשות שימוש בתוכן ללא אישור
במידה ומצאתם טעויות מכל סוג שהן, נשמח שתשלחו לנו דיווח על מנת שנוכל לתקן. ט.ל.ח.

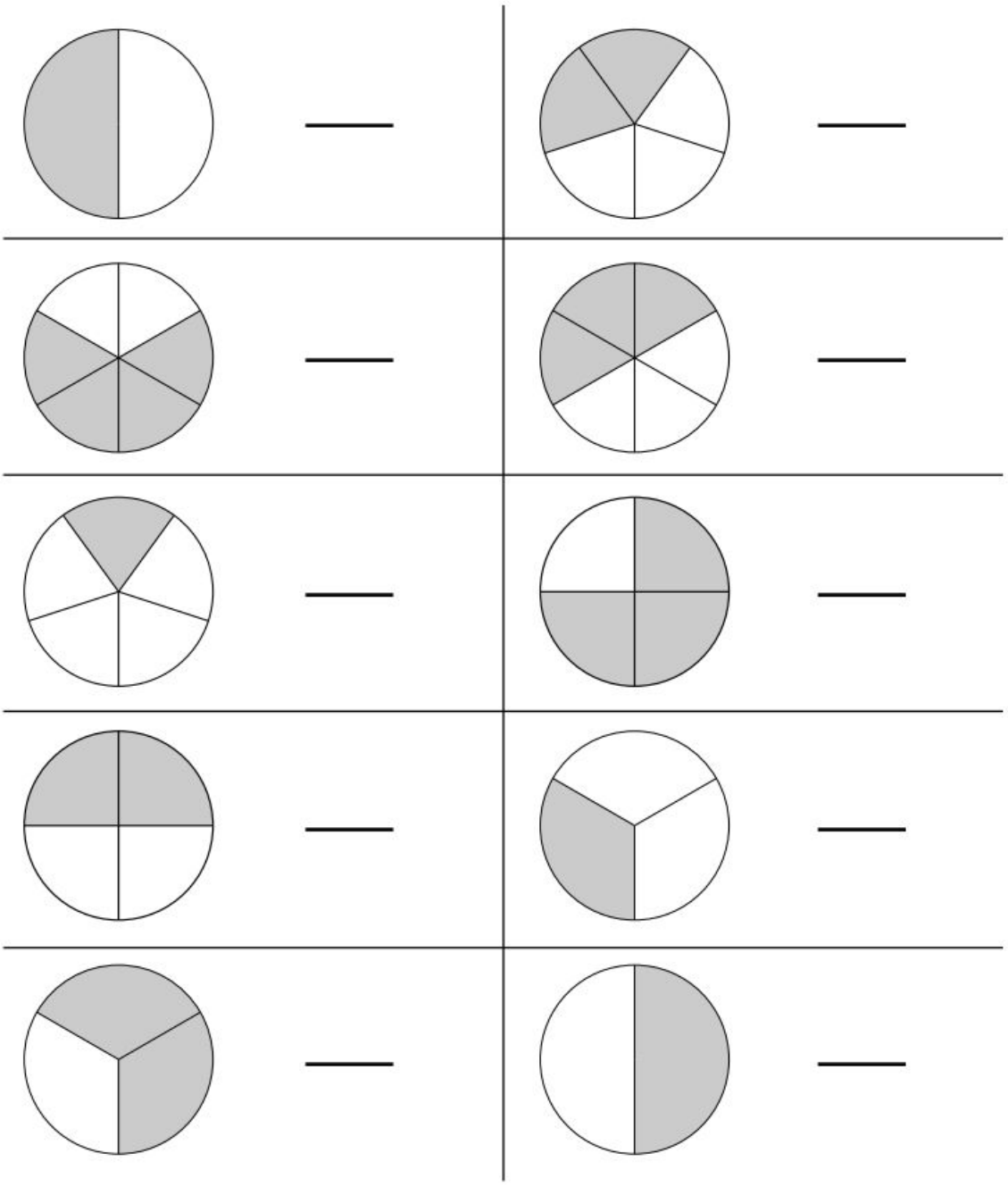

כִּתְבוּ בְּמִסְפָּר וּבְמִלִּים אֶת הַשֶּׁבֶר הַמְּתָאֵר אֶת הַחֵלֶק הַצָּבוּעַ בָּעִגּוּלִים הַבָּאִים:

© כל הזכויות שמורות לאתר גולות karnafim.co.il | אין להפיץ, להעתיק, למכור או לעשות שימוש בתוכן ללא אישור
במידה ומצאתם טעויות מכל סוג שהן, נשמח שתשלחו לנו דיווח על מנת שנוכל לתקן. ט.ל.ח.

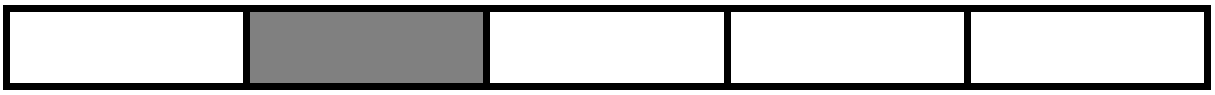

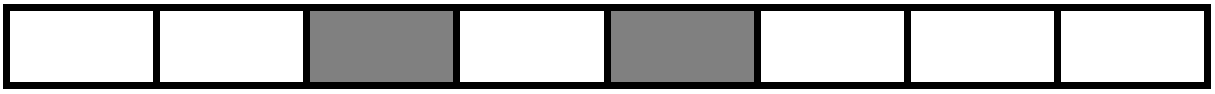

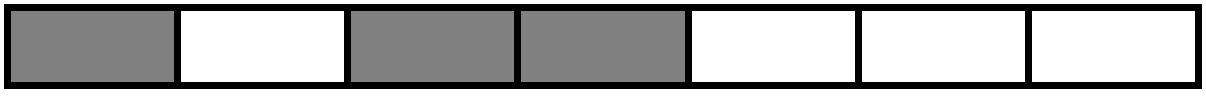

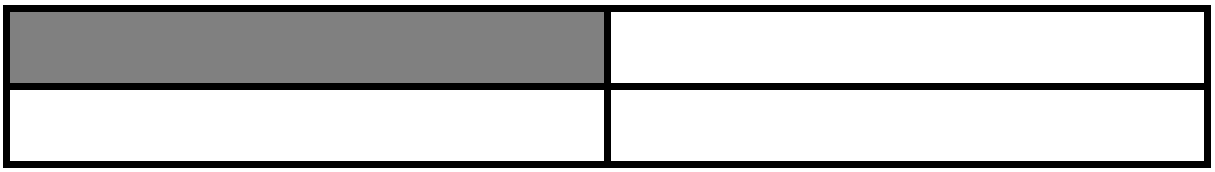

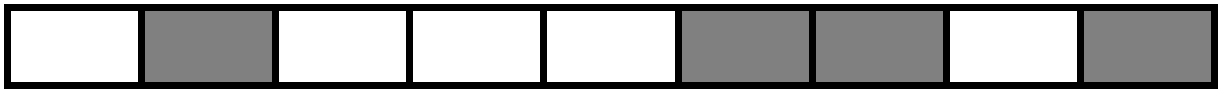

כִּתְבוּ בְּמִסְפָּר וּבְמִלִּים אֶת הַשְׁבָרִים הַמְּתֹאָרִים בְּתַרְשִׁימִים הַבָּאִים:

© כל הזכויות שמורות לאתר גולות karnafim.co.il | אין להפיץ, להעתיק, למכור או לעשות שימוש בתוכן ללא אישור
במידה ומצאתם טעויות מכל סוג שהן, נשמח שתשלחו לנו דיווח על מנת שנוכל לתקן. ט.ל.ח.

© כל הזכויות שמורות לאתר גולות karnafim.co.il | אין להפיץ, להעתיק, למכור או לעשות שימוש בתוכן ללא אישור
במידה ומצאתם טעויות מכל סוג שהן, נשמח שתשלחו לנו דיווח על מנת שנוכל לתקן. ט.ל.ח.

© כל הזכויות שמורות לאתר גולות karnafim.co.il | אין להפיץ, להעתיק, למכור או לעשות שימוש בתוכן ללא אישור
במידה ומצאתם טעויות מכל סוג שהן, נשמח שתשלחו לנו דיווח על מנת שנוכל לתקן. ט.ל.ח.